ГРУПА Б

УЧАСТНИК № .....

19.02.2022 г.

СЪСТЕЗАНИЕ ПО МАТЕМАТИКА

Решавай с ДРУЖБА!

за деца от ПГ - 6 г. (IV група)

1.

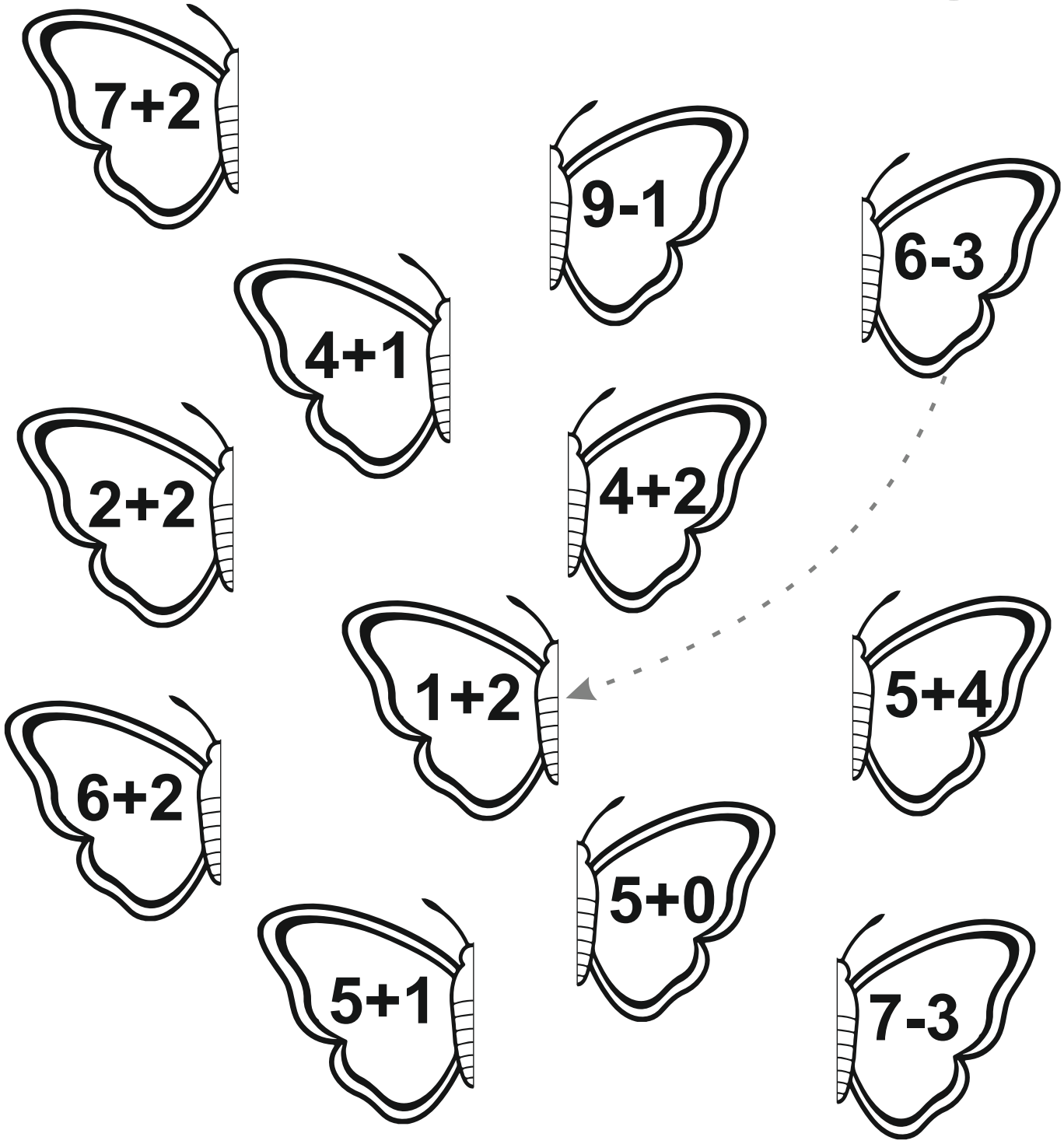

ЗАДАЧА (5 точки)

+ −

2. ЗАДАЧА (6 точки)

> < =

3 ☐ 4

5 ☐ 9

4 − 0 ☐ 7

3 + 6 ☐ 2 + 7

9 − 3 ☐ 2 + 3

3 + 5 ☐ 6 + 1

3. ЗАДАЧА (4 точки)

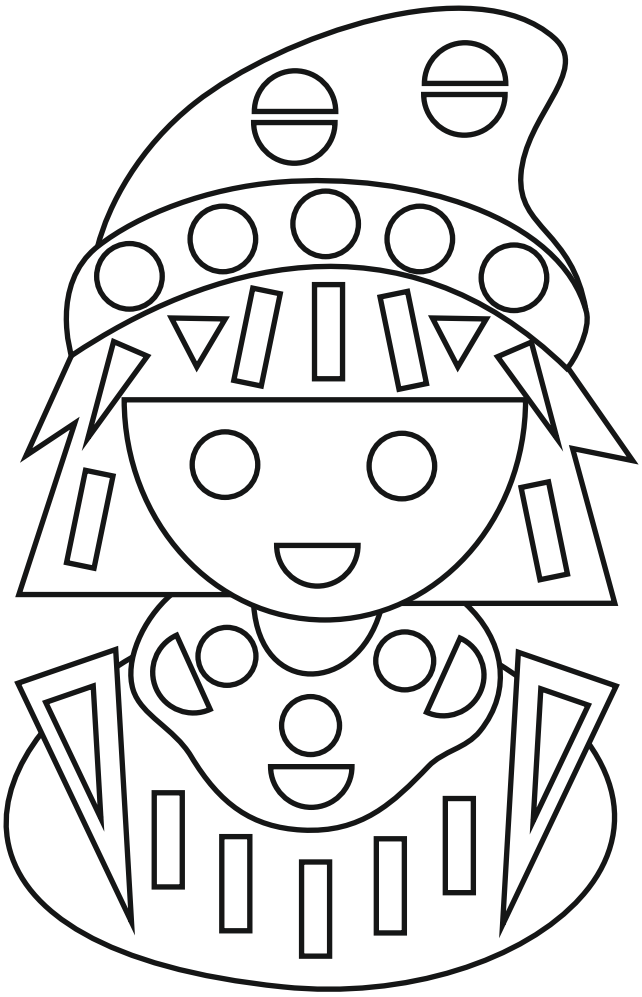

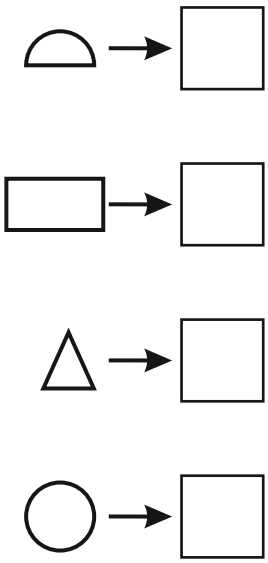

4. ЗАДАЧА (5 точки)

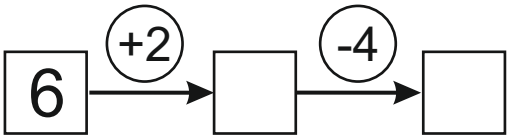

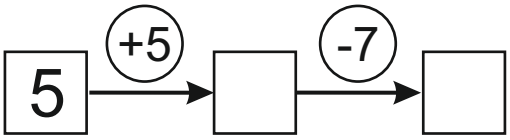

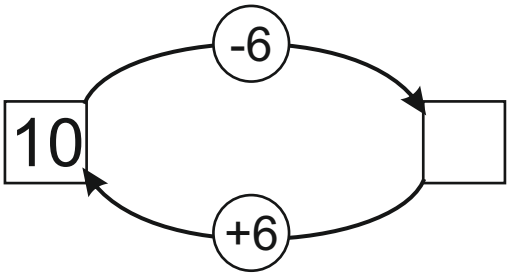

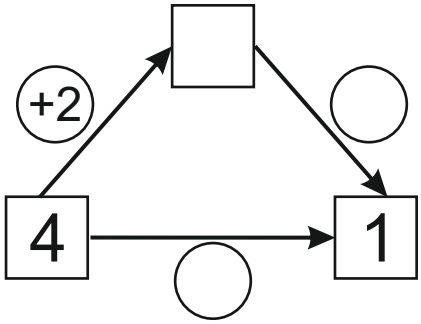

5. ЗАДАЧА (2 точки)

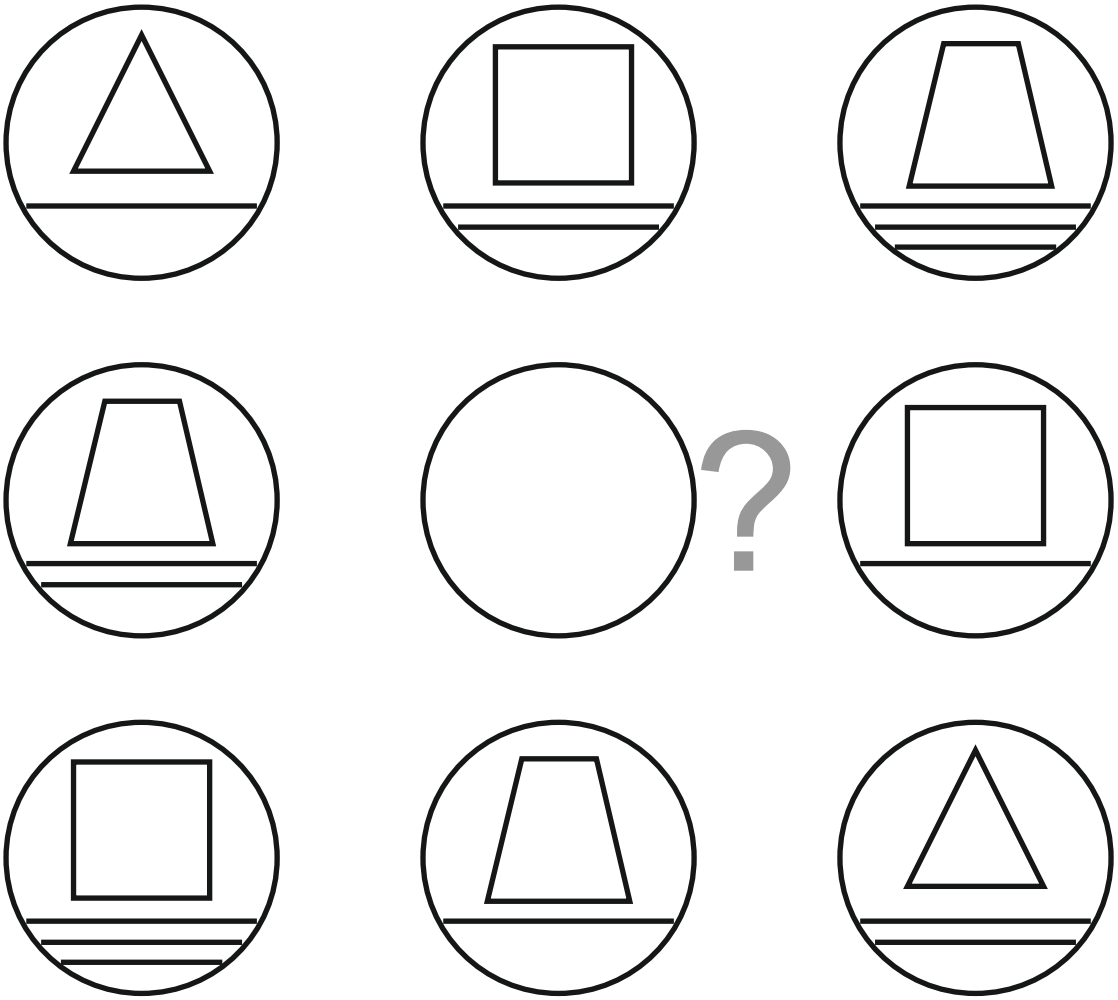

6. ЗАДАЧА (3 точки)

6	5	3	2	4	1

+ + =

+ + =

+ + =

7.

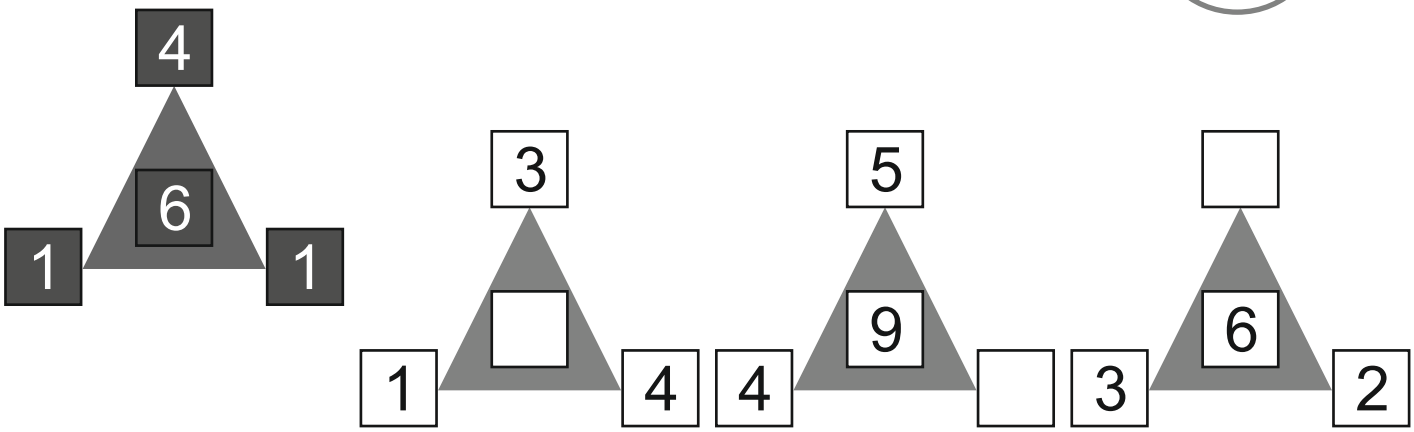

ЗАДАЧА (3 точки)

8.

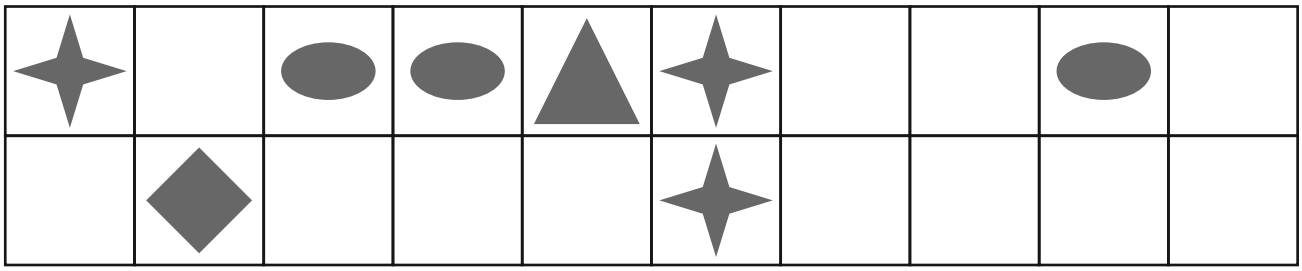

ЗАДАЧА (6 точки)

9.

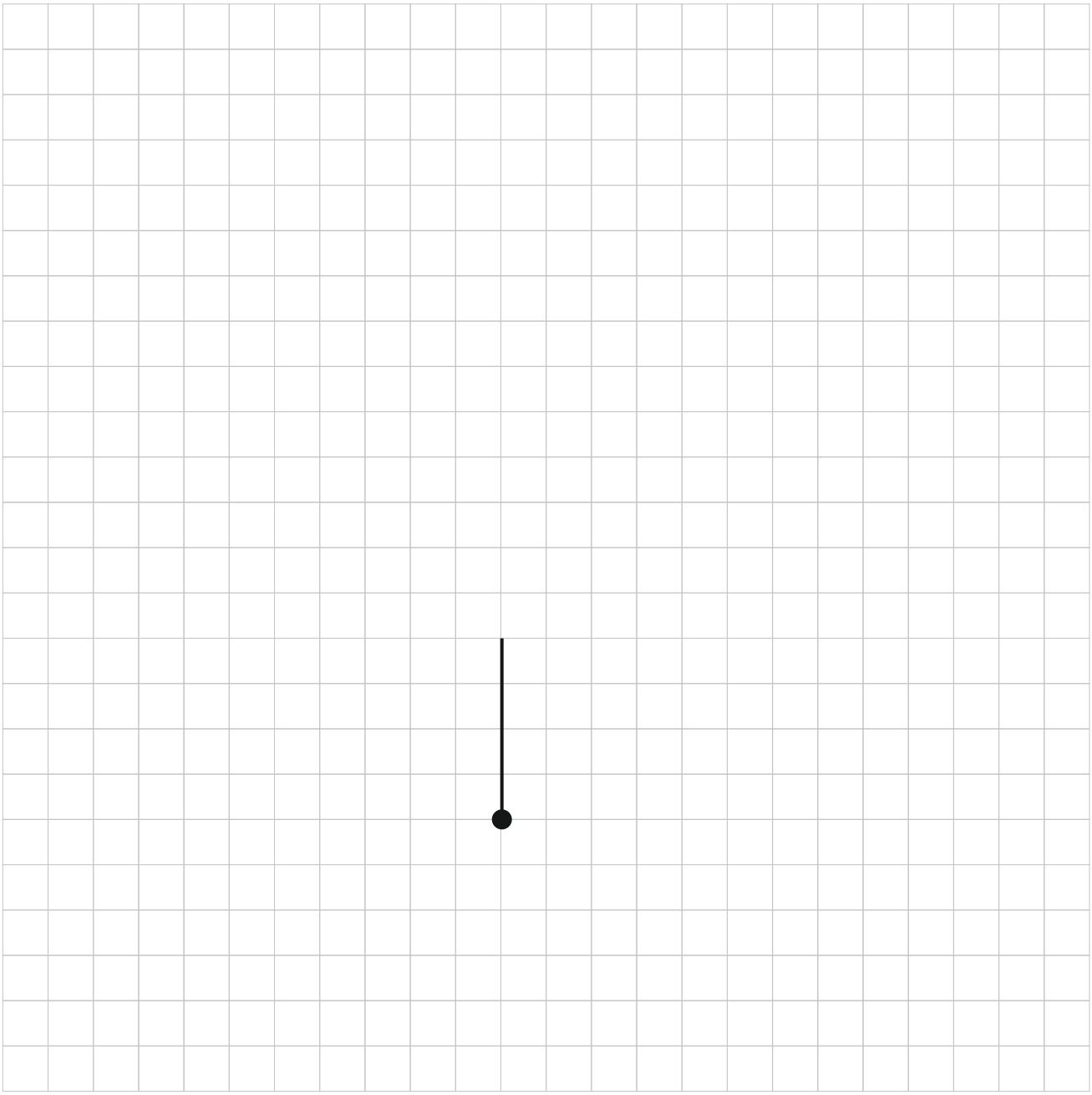

ЗАДАЧА (7 точки)

4↑	10→	4↓	1←	1↙	1←	1↖	8←
1↙	1←	1↖	1←	2↖	2↑	2↗	2→
2↑	1↗	3→	5↓				

10.

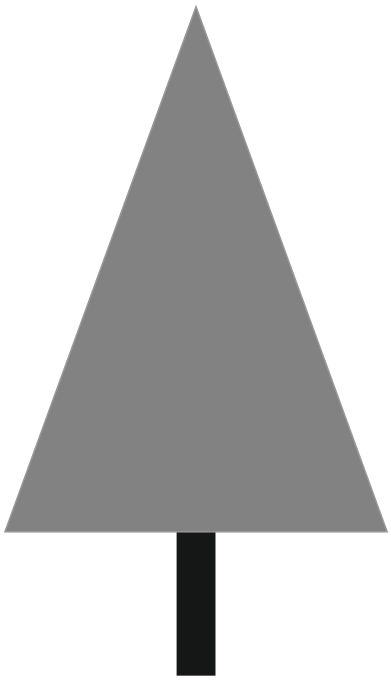

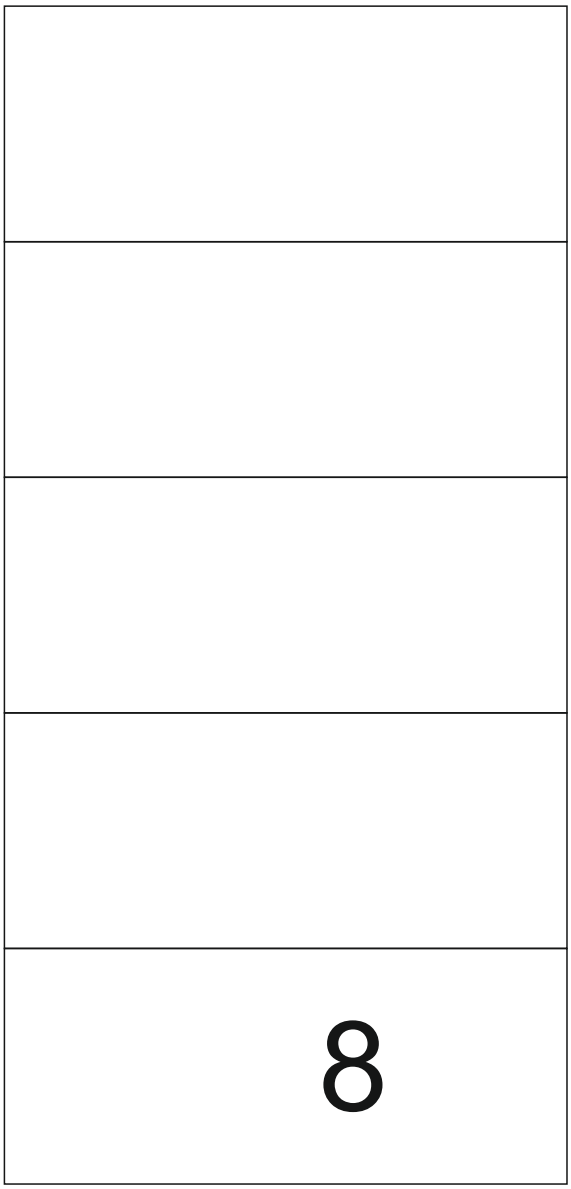

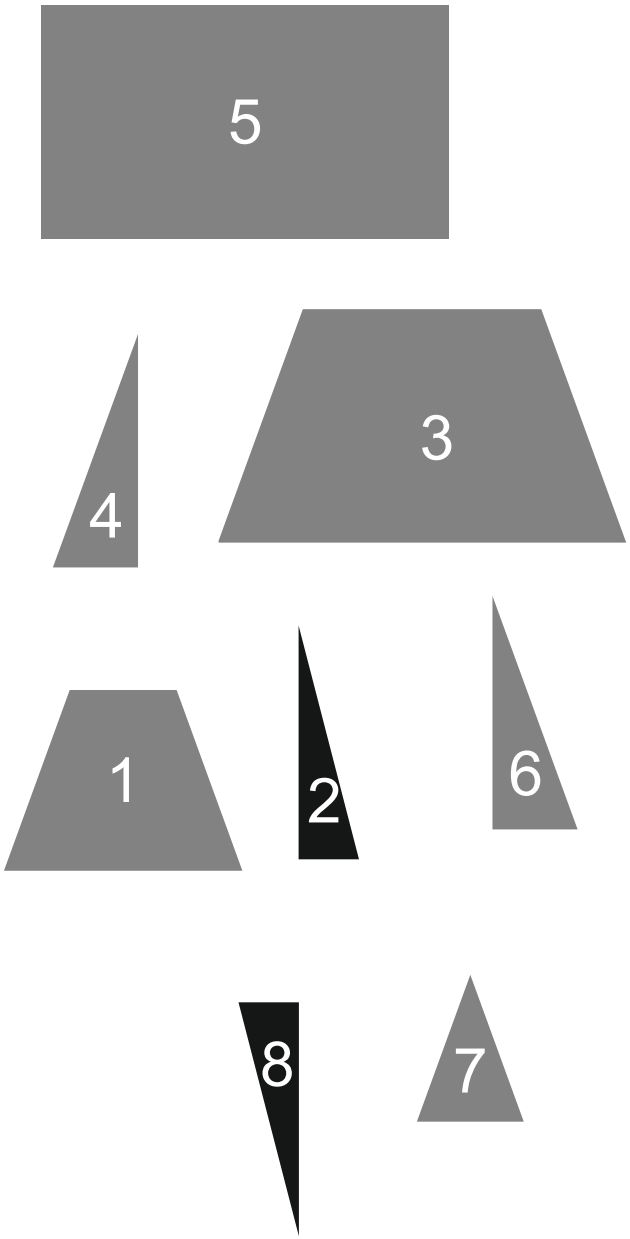

ЗАДАЧА (9 точки)