ГРУПА Б

УЧАСТНИК № .....

15.02.2020 г.

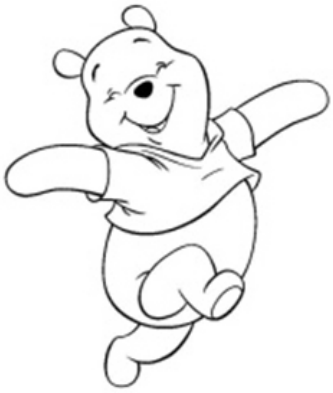

СЪСТЕЗАНИЕ ПО МАТЕМАТИКА

Решавай с ДРУЖБА!

за деца от ПГ - 6 г. (IV група)

"Задачите на Мечо Пух!"

1 ЗАДАЧА (3 т.)

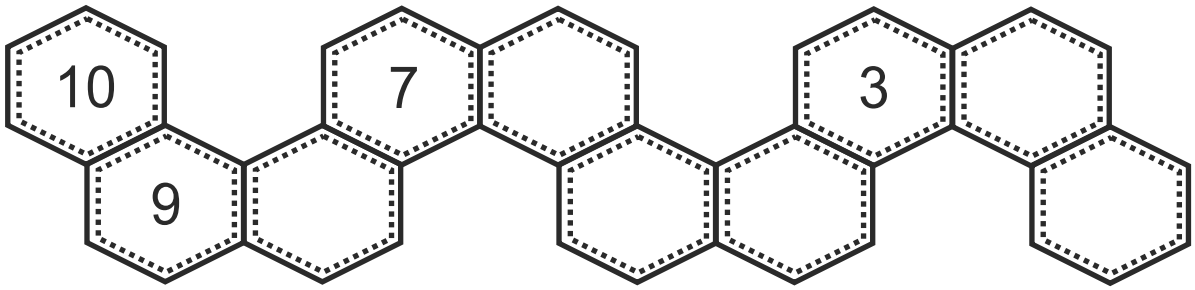

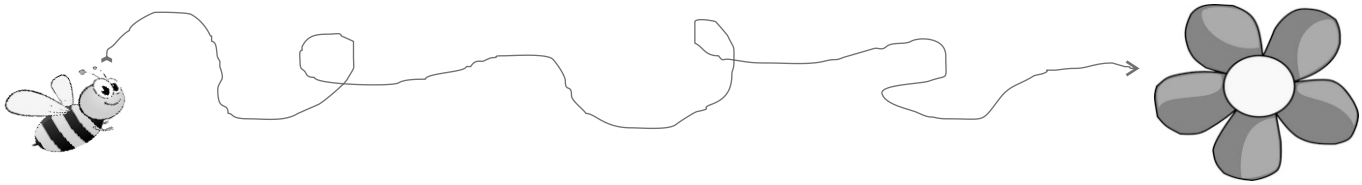

2 ЗАДАЧА (7 т.)

< >	+	–	=

7 ⬡ 3 = 10

6 ⬡ 1 = 3 ⬡ 2

6 = 8 ⬡ 2

9 – 7 ⬡ 0 + 2

4 + 3 ⬡ 9

5 + 1 ⬡ 10 – 7

3 ЗАДАЧА (5 т.)

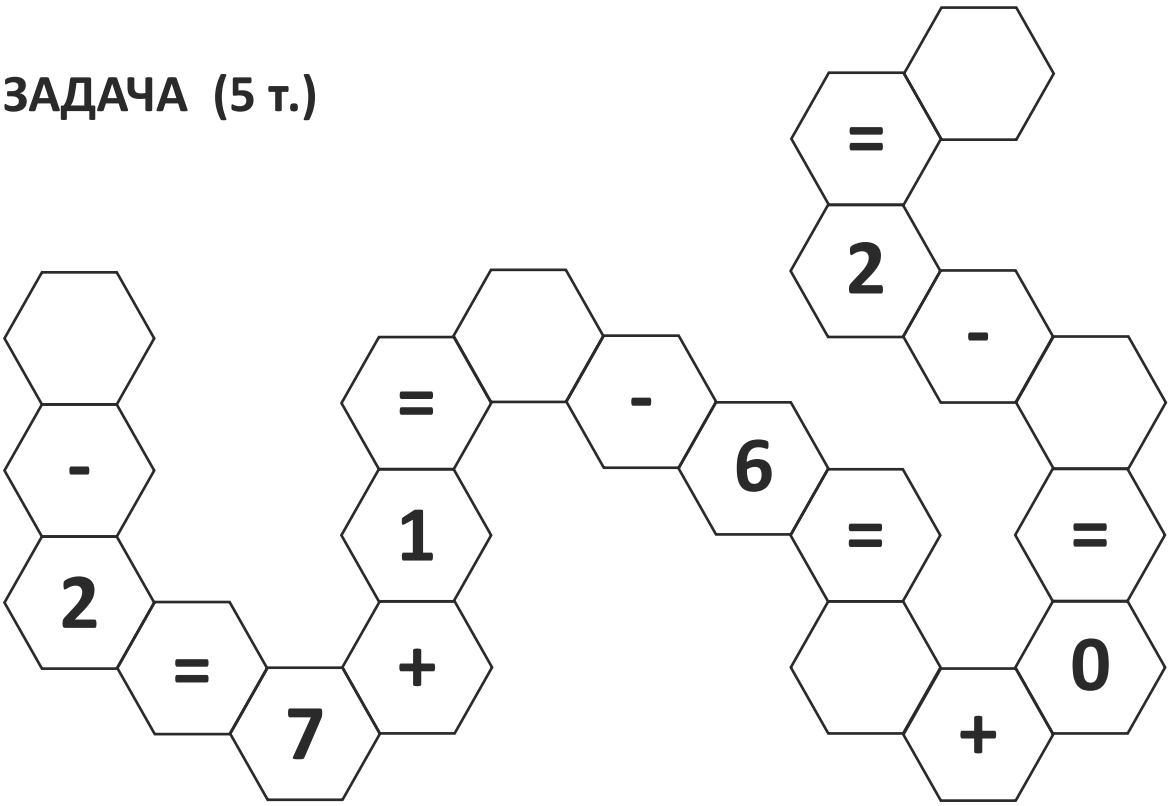

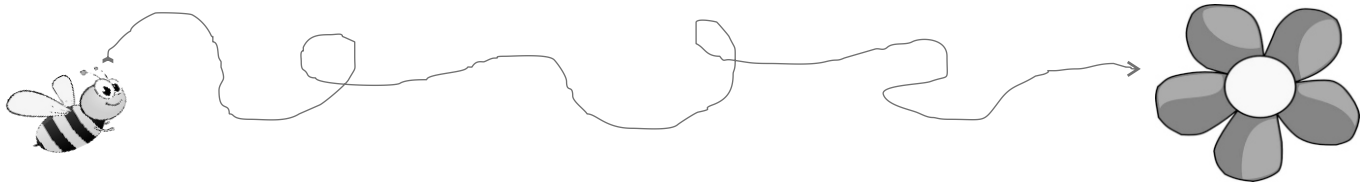

4 ЗАДАЧА (6 т.)

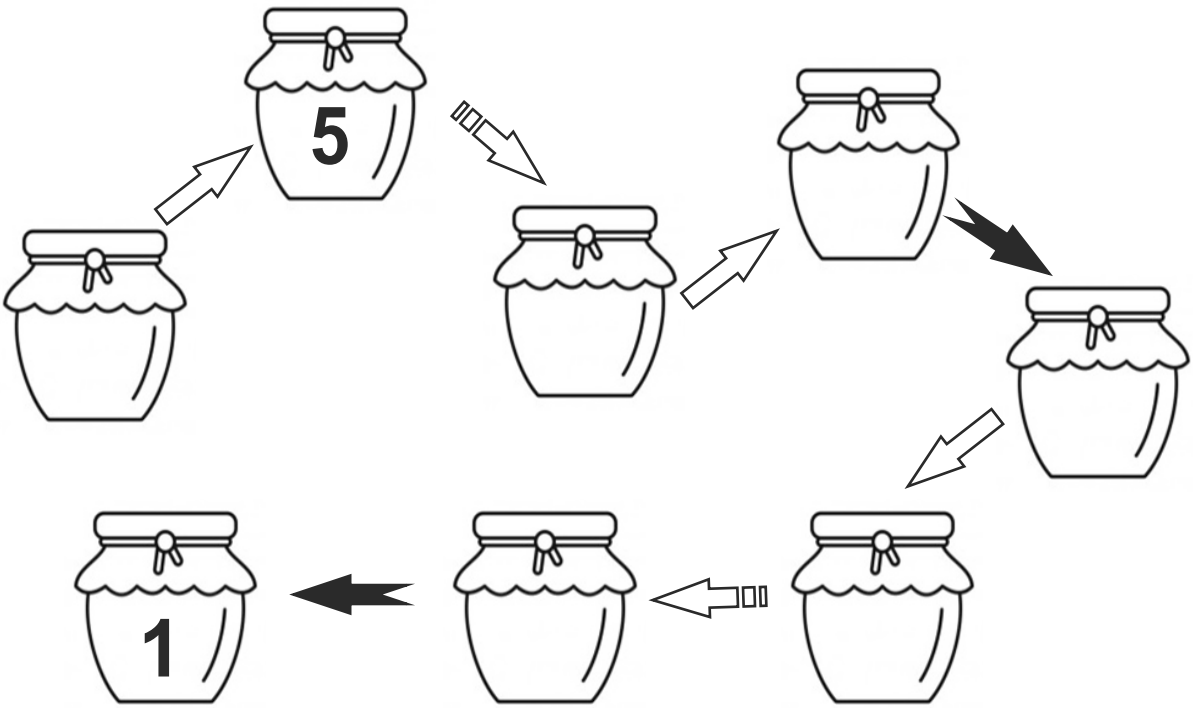

5 ЗАДАЧА (5 т.)

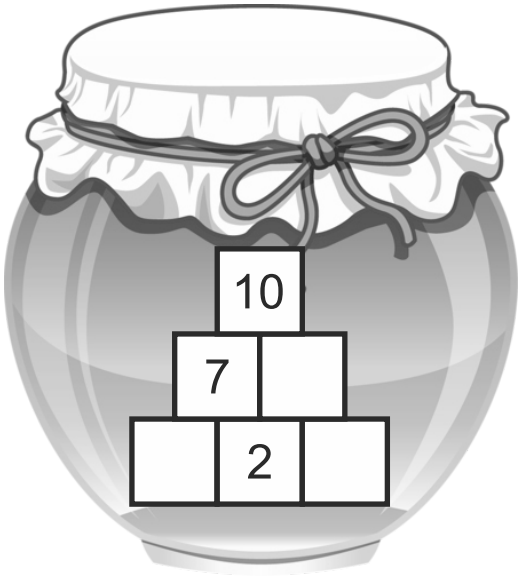

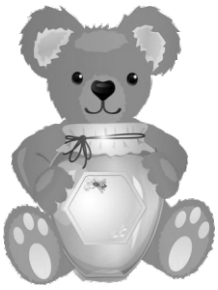

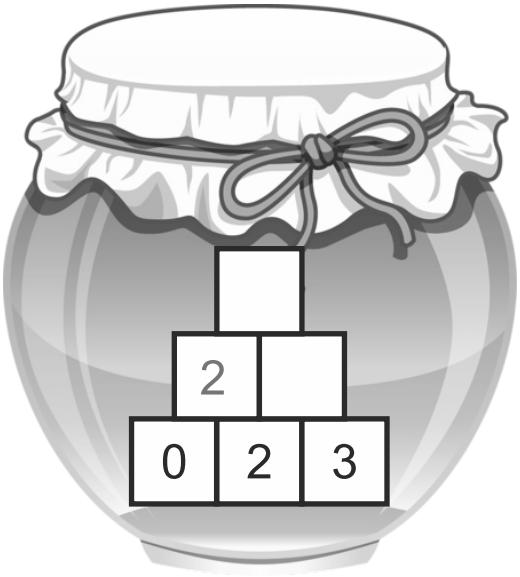

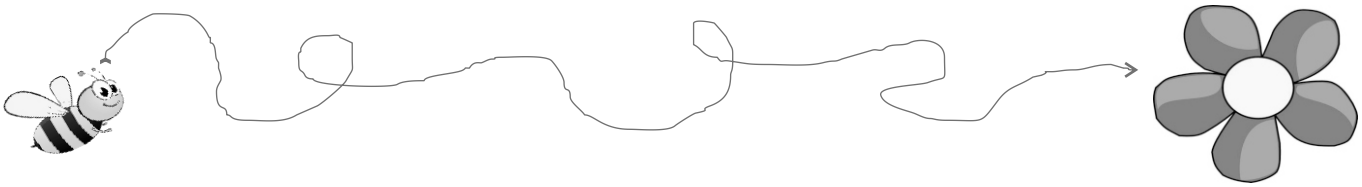

6 ЗАДАЧА (4 т.)

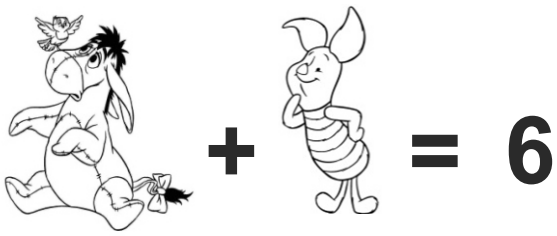

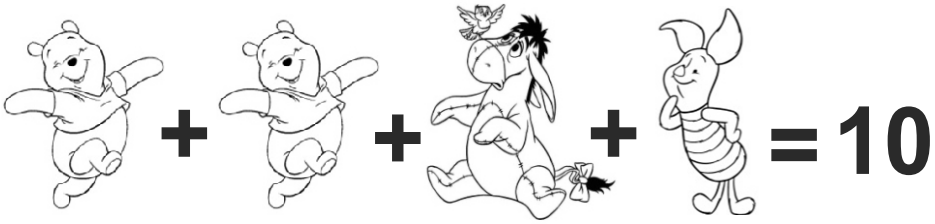

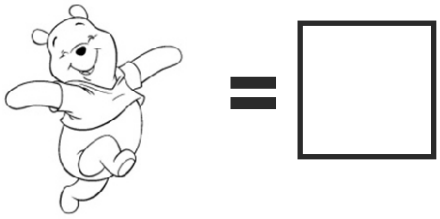

7 ЗАДАЧА (6 т.)

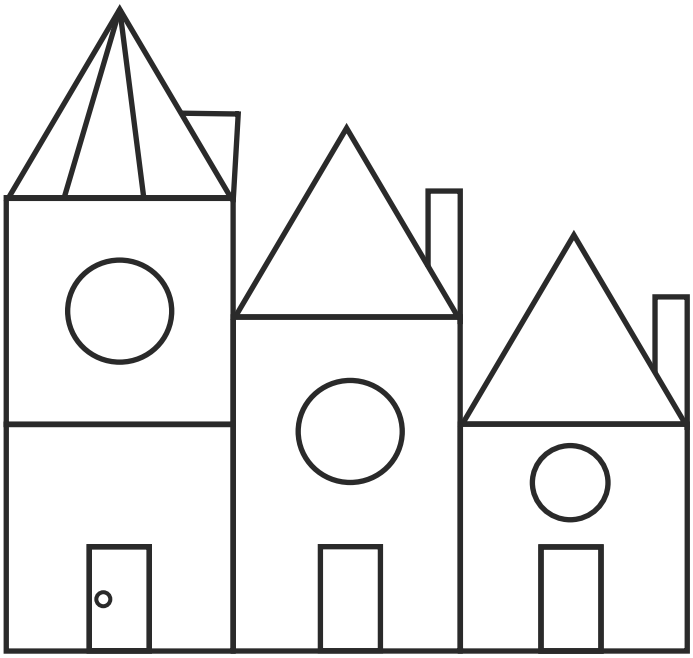

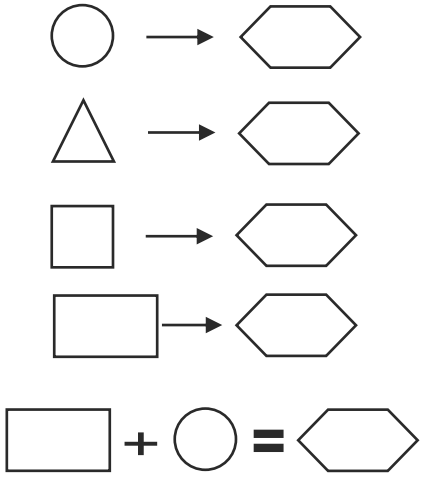

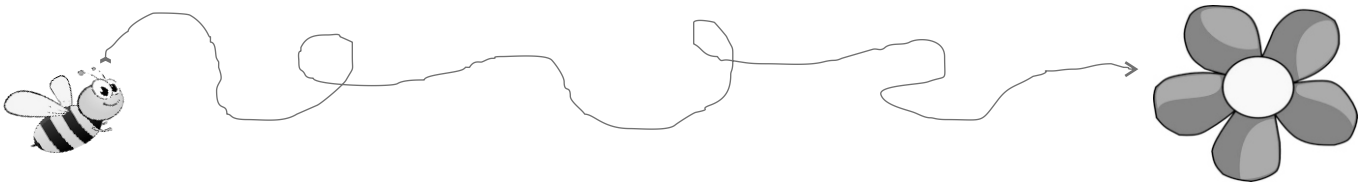

8 ЗАДАЧА (3 т.)

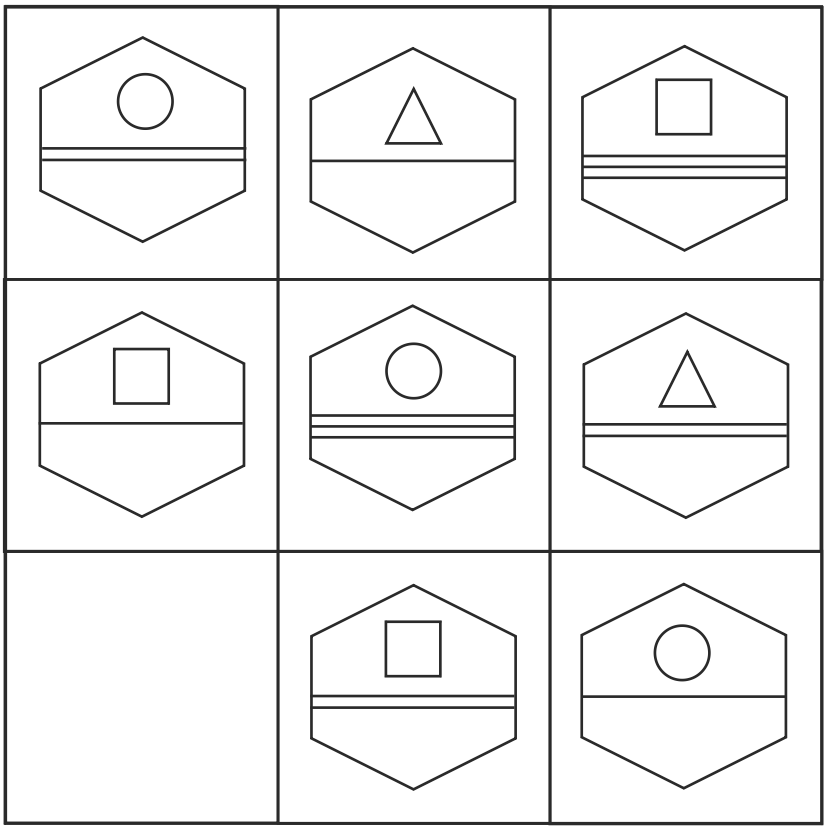

9 ЗАДАЧА (5 т.)

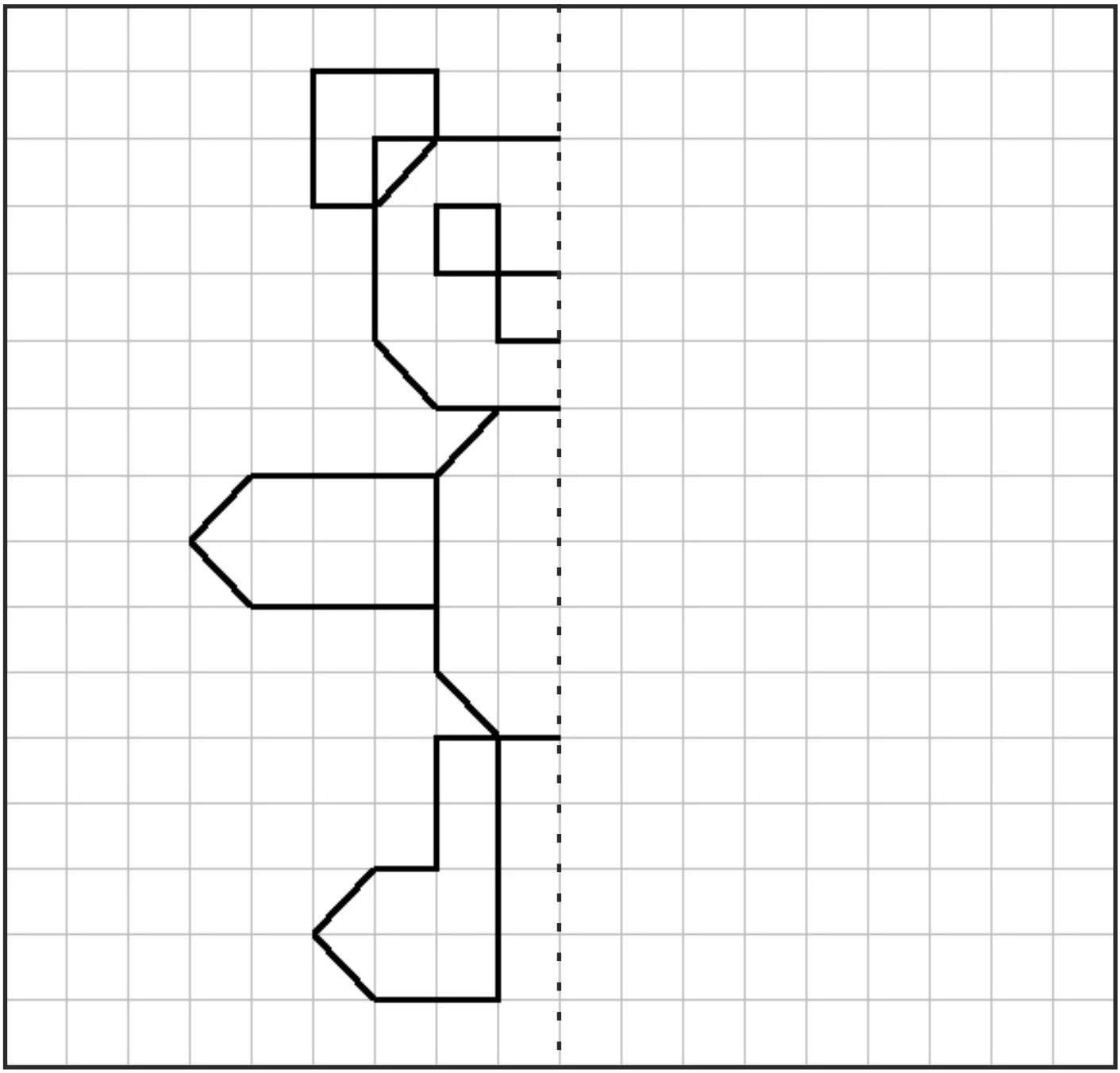

10 ЗАДАЧА (12 т.)

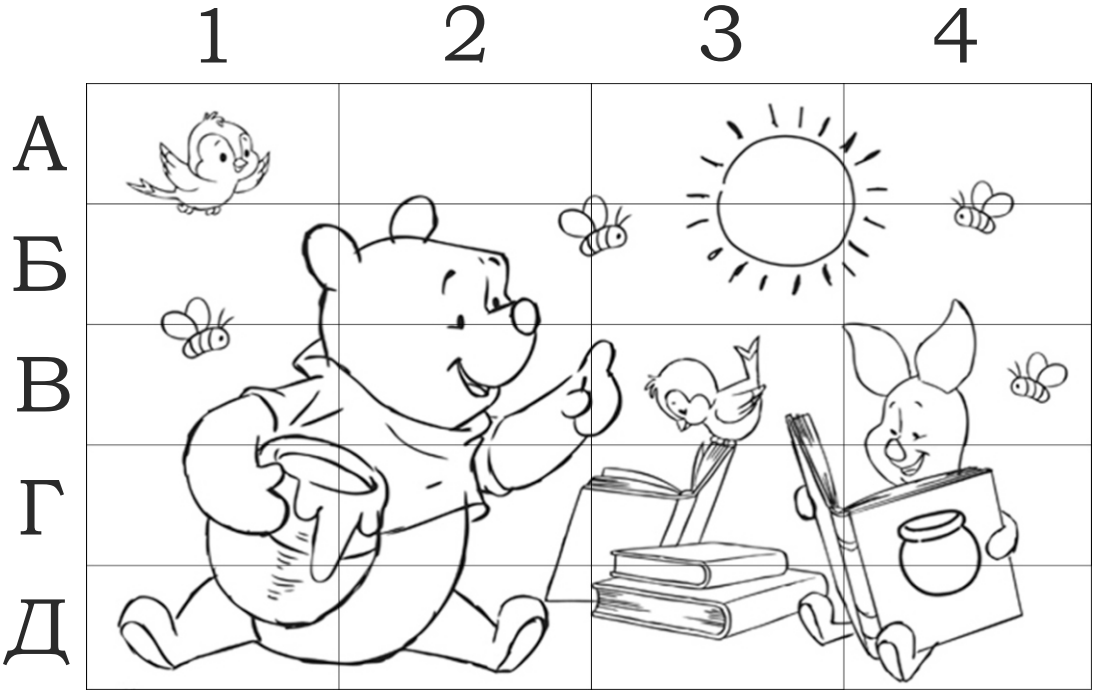

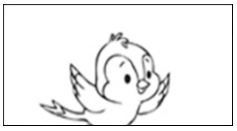

А1 Б2 В3 Г2
Д3 А1 Б4 А4

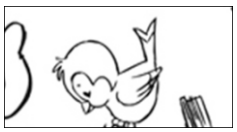

А3 Б2 Г3 Г2
Д3 А4 Б4 В3

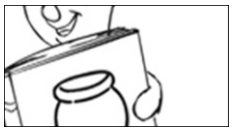

А2 А4 Б1 Б4
Д2 В4 Г3 Г4

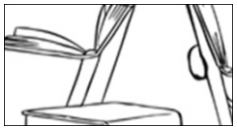

Г3 А1 А3 В3
Г4 Б2 Б3 А2

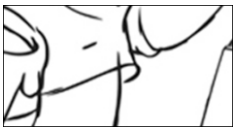

Б1 А4 Б4 Г2
Д4 А1 Б3 В4

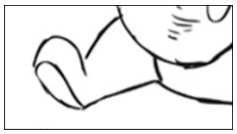

Д1 Д2 В1 Г2
А1 А2 Б1 Б3

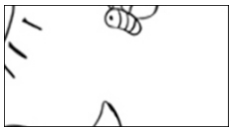

Б3 Б2 В3 А2
Д3 А1 Б4 Г2