ГРУПА А

УЧАСТНИК № .....

19.02.2022 г.

СЪСТЕЗАНИЕ ПО МАТЕМАТИКА

Решавай с ДРУЖБА!

за деца от ПГ - 6 г. (IV група)

1.

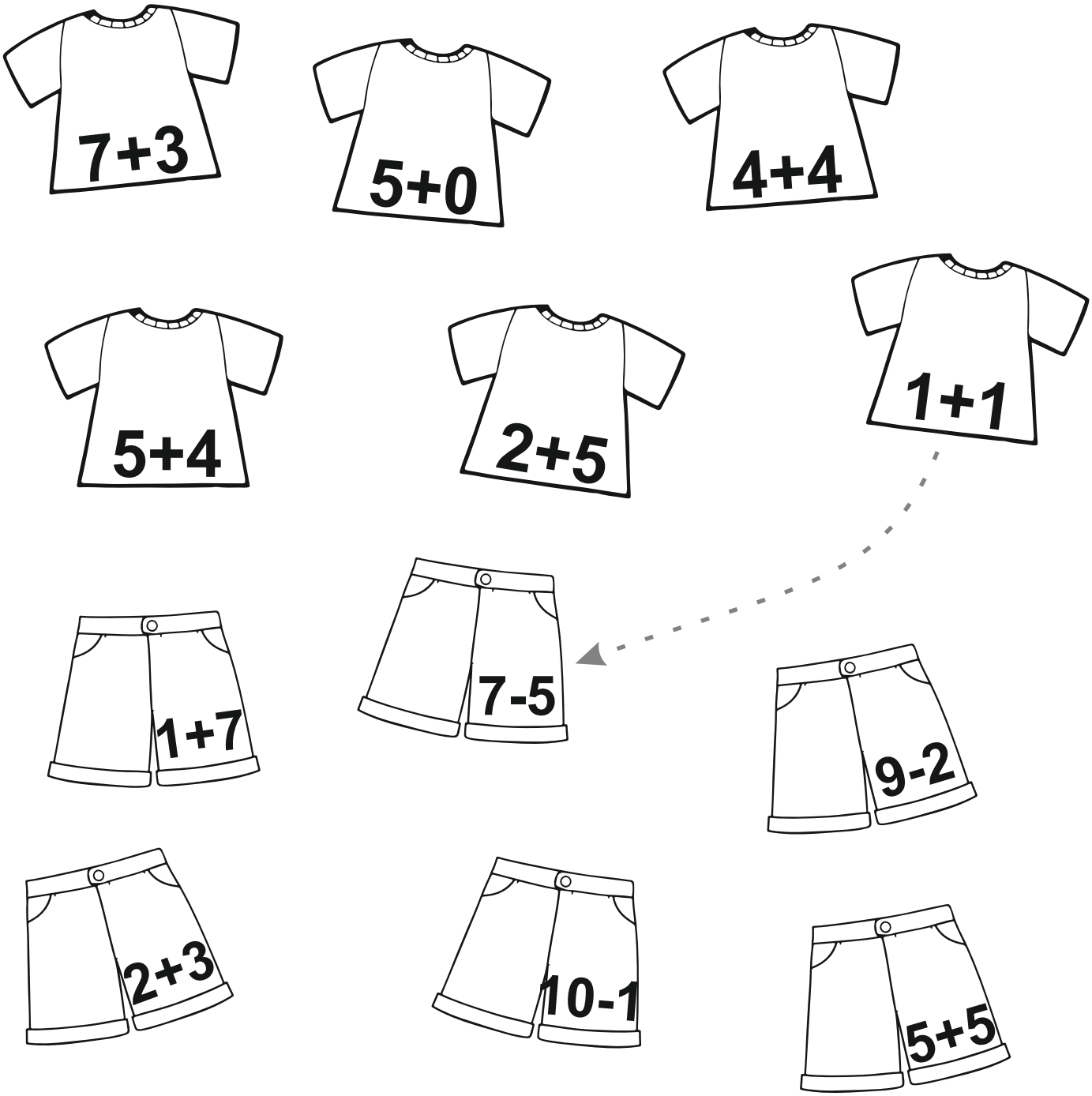

ЗАДАЧА (5 точки)

+ −

2. ЗАДАЧА (6 точки)

> < =

5 ☐ 4

3 ☐ 9

6 − 0 ☐ 7

3 + 5 ☐ 2 + 6

9 − 7 ☐ 2 + 3

4 + 5 ☐ 6 + 1

3. ЗАДАЧА (4 точки)

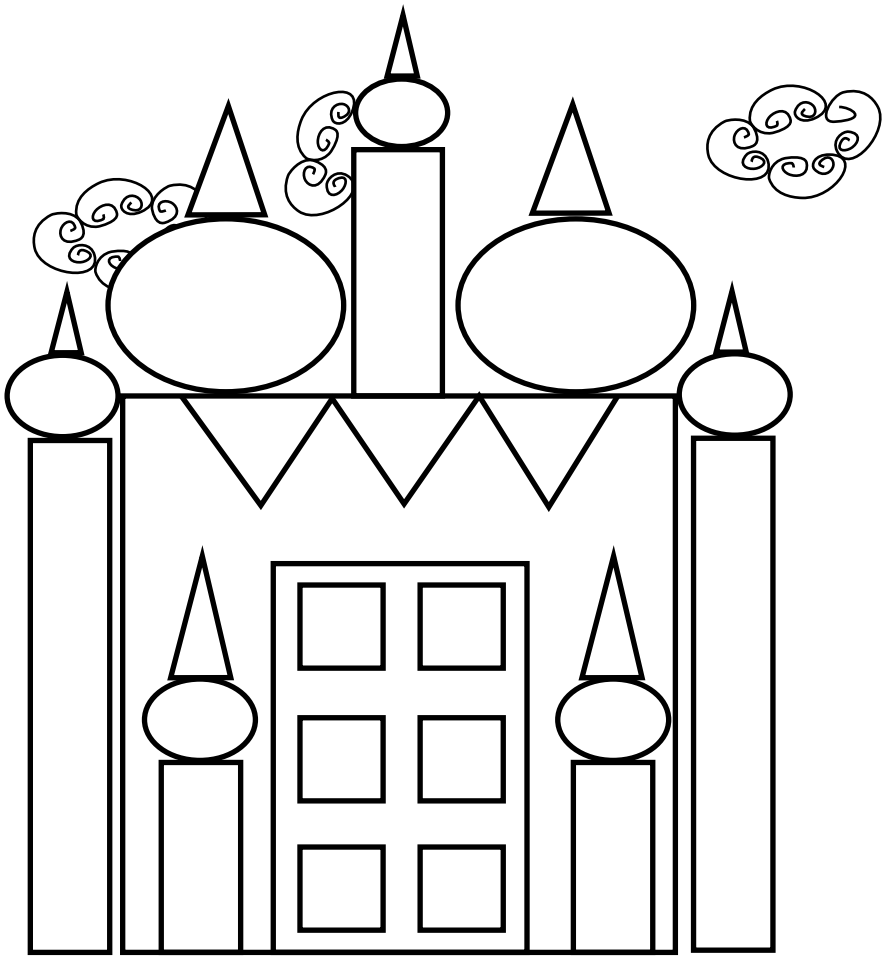

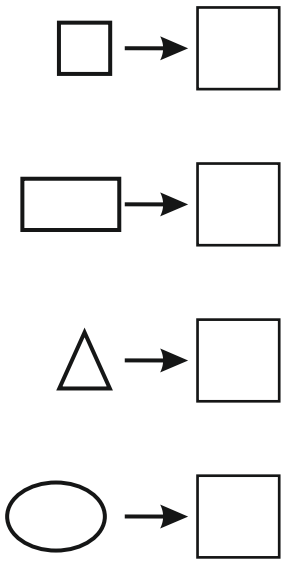

4. ЗАДАЧА (5 точки)

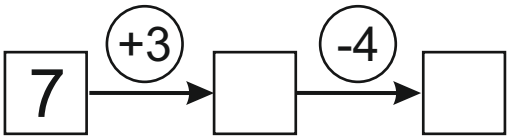

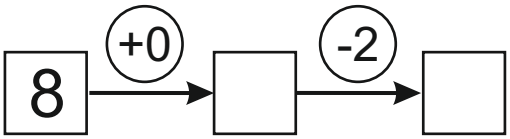

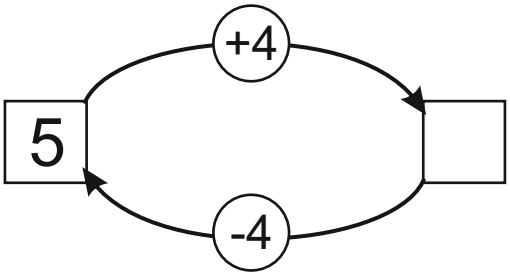

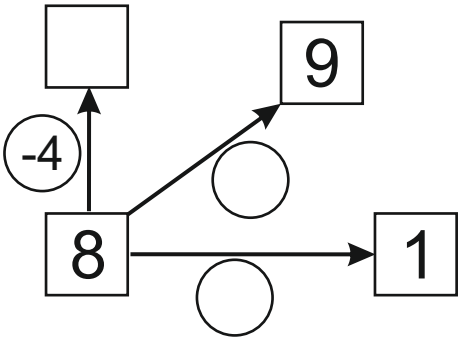

5. ЗАДАЧА (2 точки)

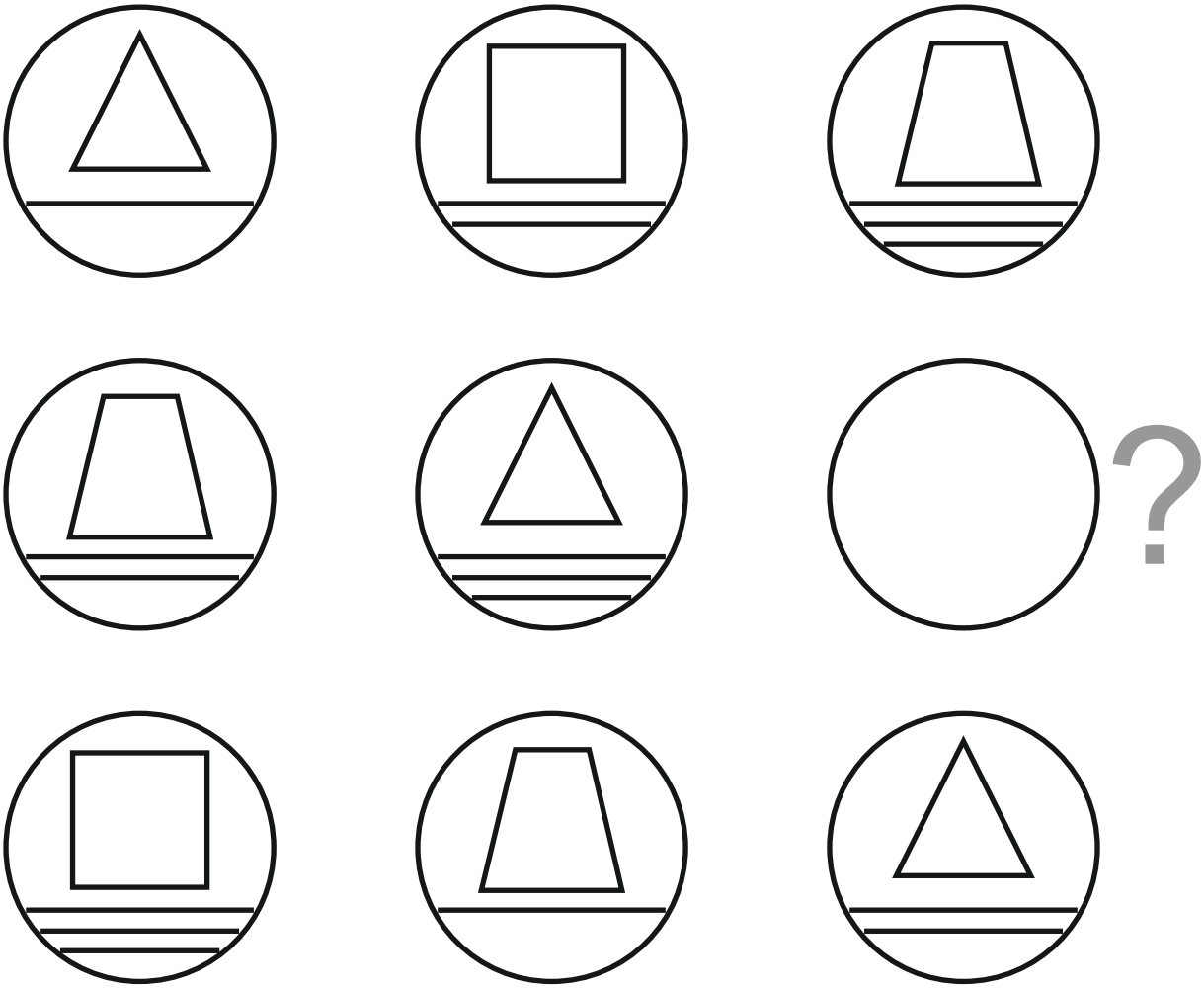

6. ЗАДАЧА (3 точки)

6	5	3	2	4	1

+ + =

+ + =

+ + =

7.

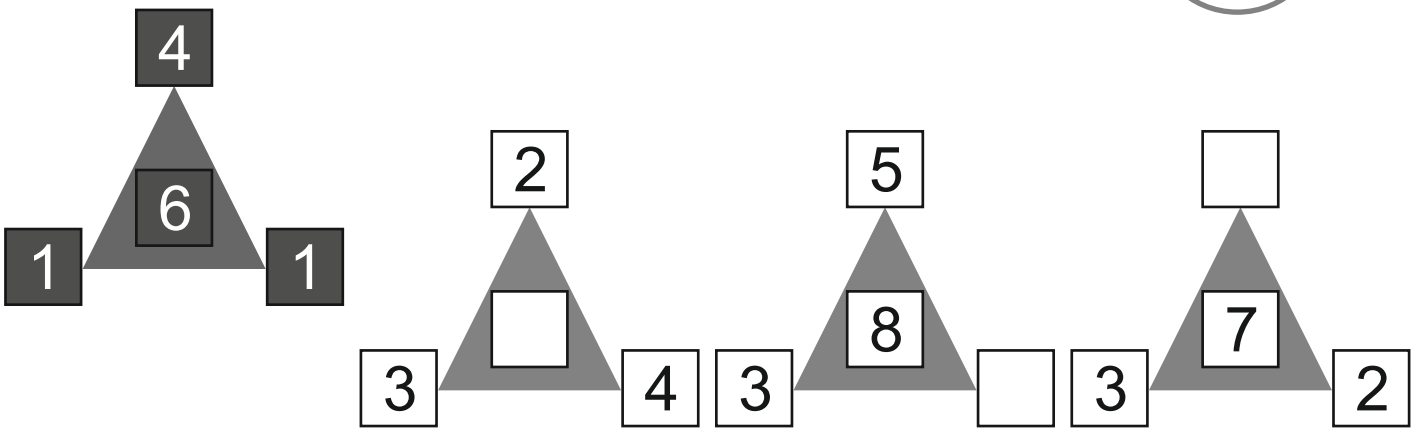

ЗАДАЧА (3 точки)

8.

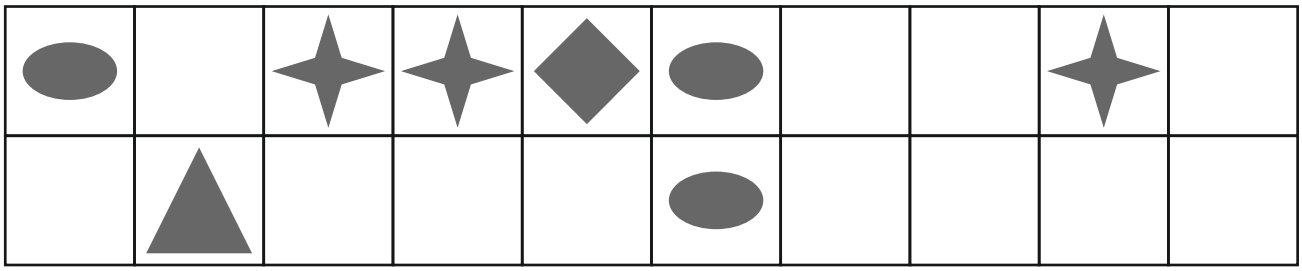

ЗАДАЧА (6 точки)

9. ЗАДАЧА (7 точки)

1↓	2←	3↑	1←	3↓	2←	1↑	1→
5↑	2←	1↑	3→	1↑	1←	3↑	3→
3↓	1←	1↓	3→	1↓	2←	5↓	1→

10.

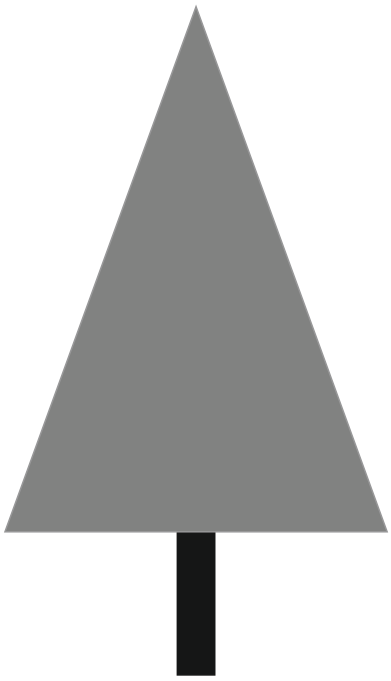

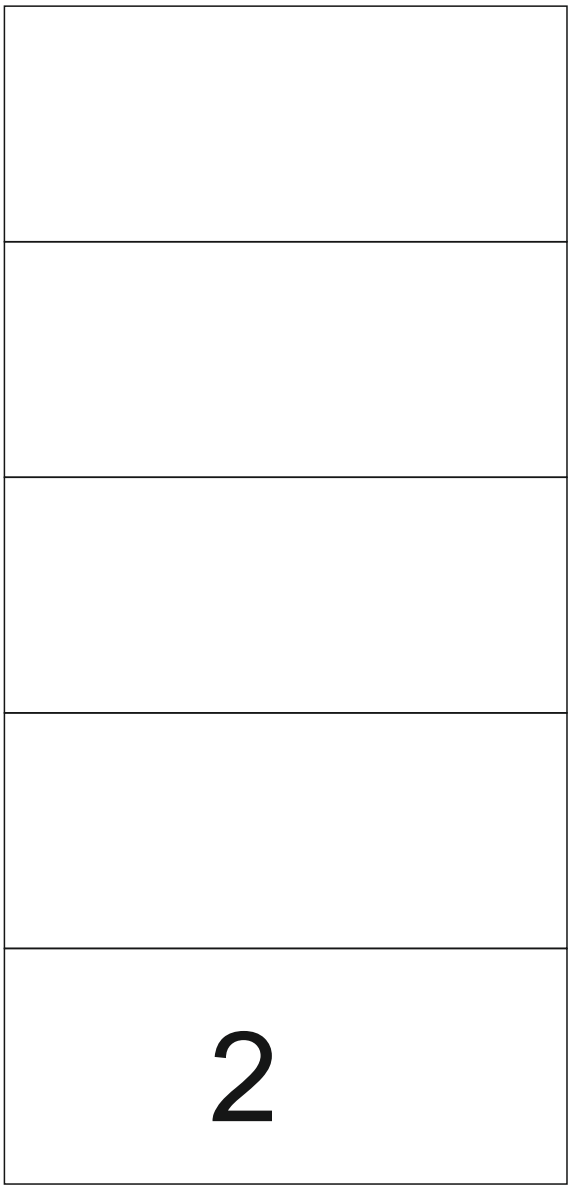

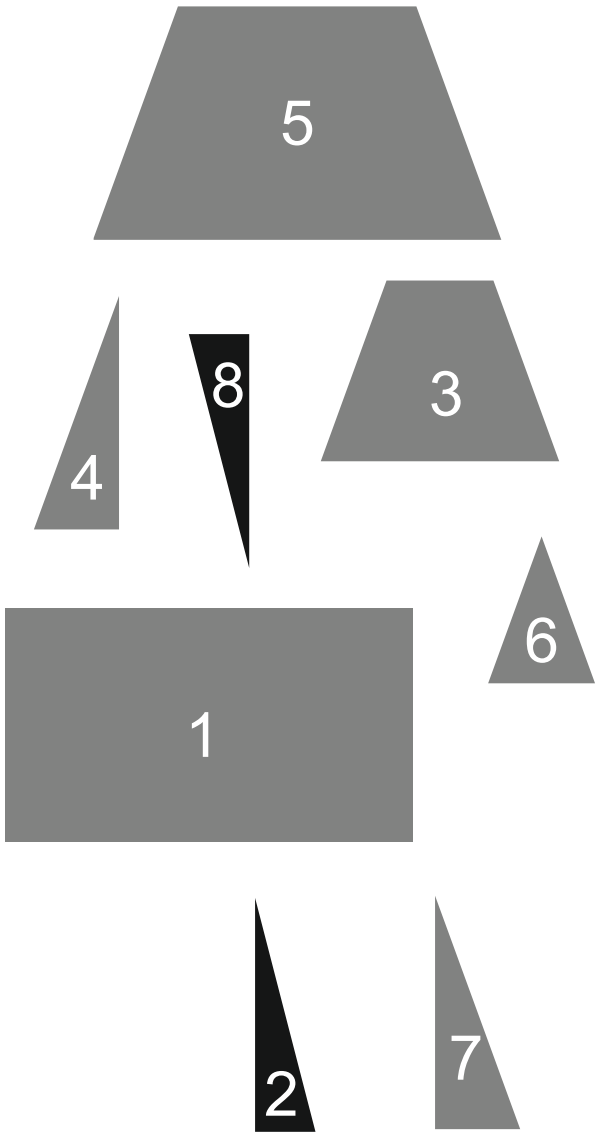

ЗАДАЧА (9 точки)