ГРУПА А

Участник № .....

СЪСТЕЗАНИЕ ПО МАТЕМАТИКА

Решавай с ДРУЖБА!

за деца от ПГ - 6 г. (IV група)

17.02.2024г.

1 ЗАДАЧА

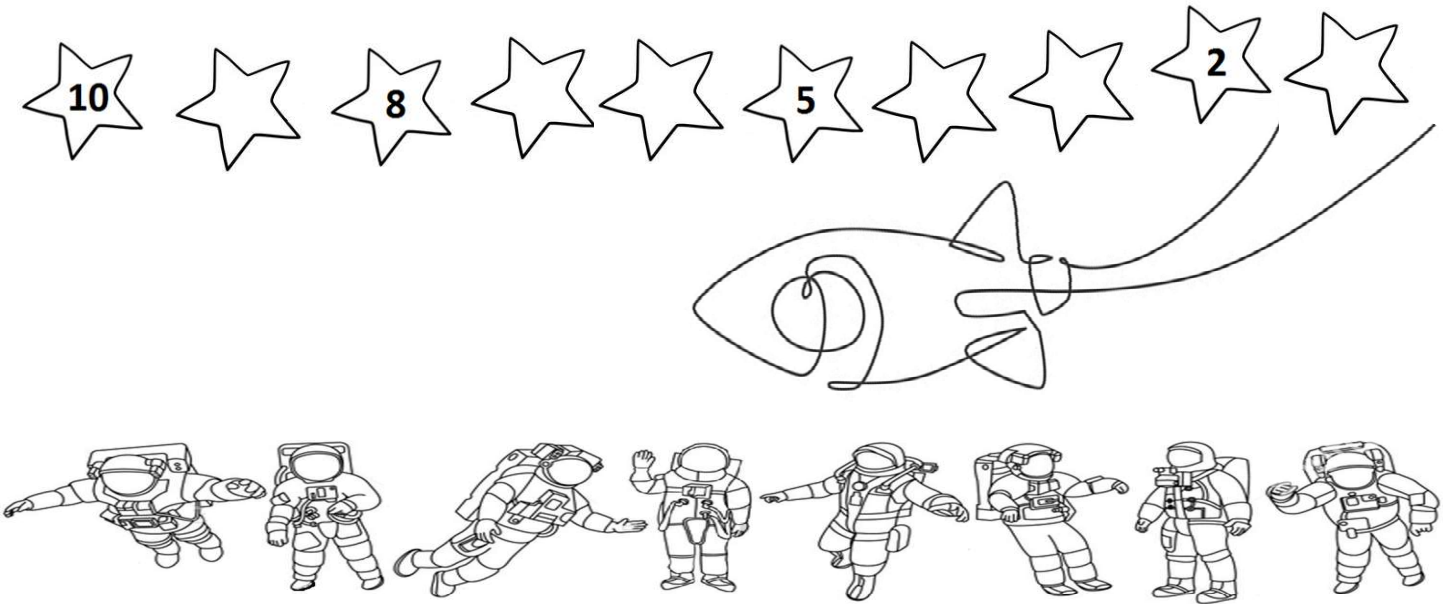

2 ЗАДАЧА

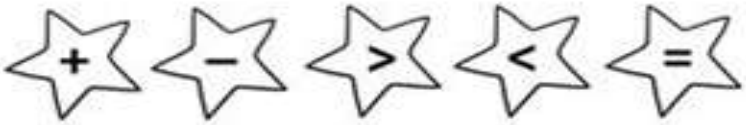

4 ☆ 2 = 6 ☆ 4

10 ☆ 2 = 7 ☆ 1

5 + 4 ☆ 3 + 7

9 - 7 ☆ 0 + 2

3 ЗАДАЧА

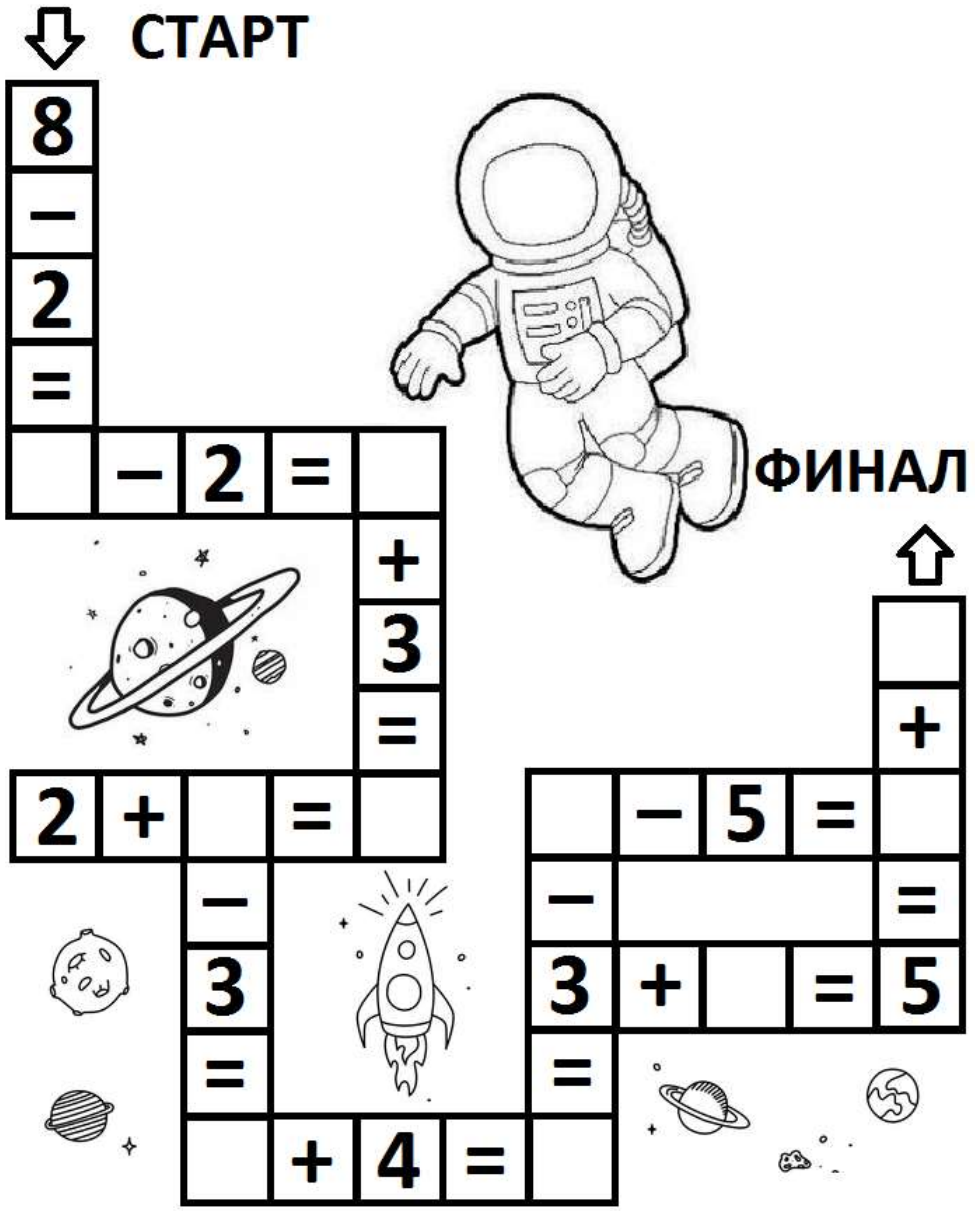

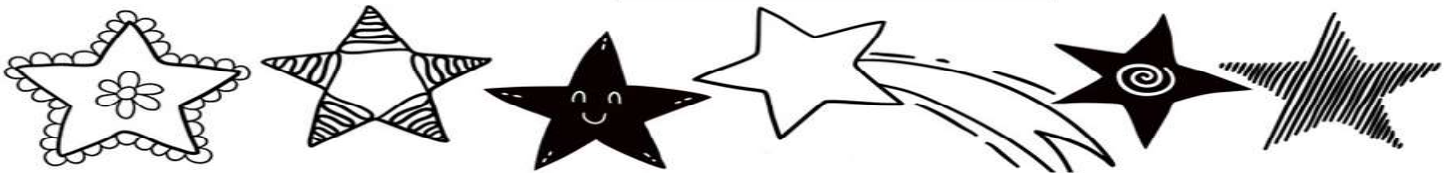

4 ЗАДАЧА

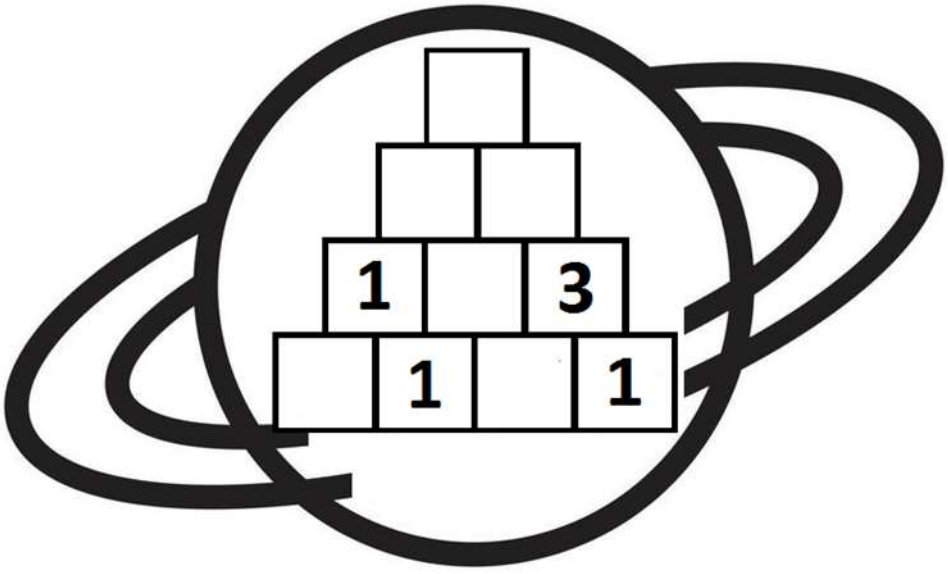

5 ЗАДАЧА

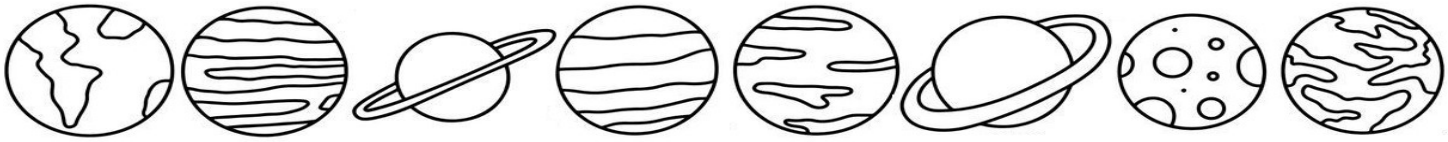

1	2	3	5

+ + = ?

+ – = ?

– + = ?

– + = ?

6 ЗАДАЧА

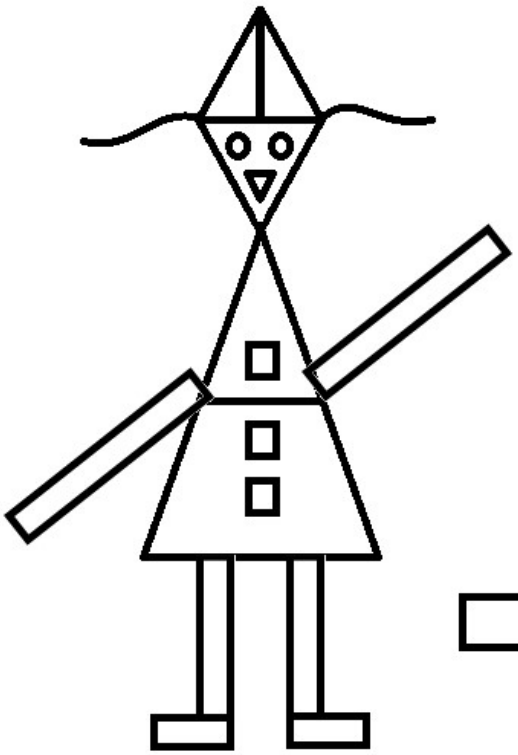

△ =

▭ =

□ =

○ =

▭ + □ – ○ =

7 ЗАДАЧА

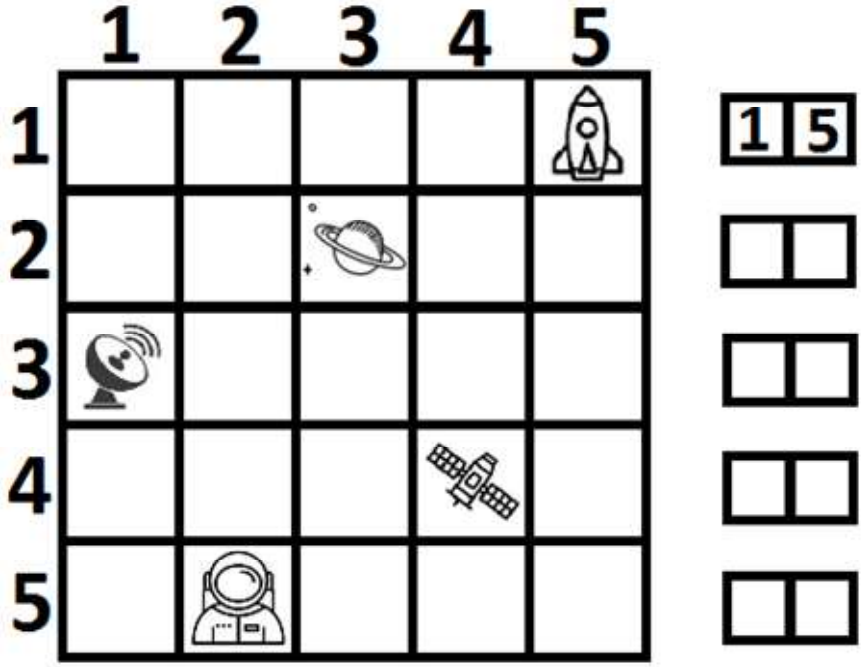

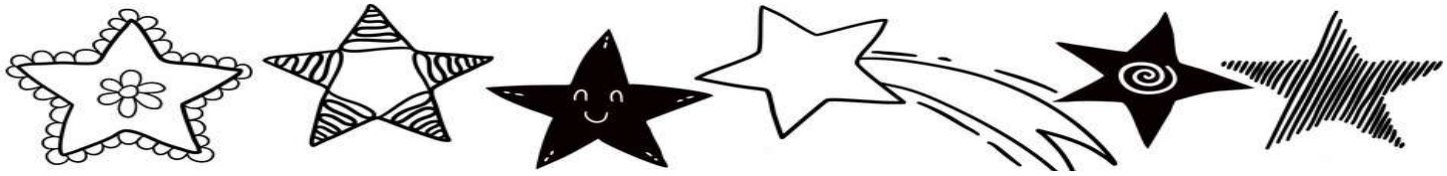

8 ЗАДАЧА

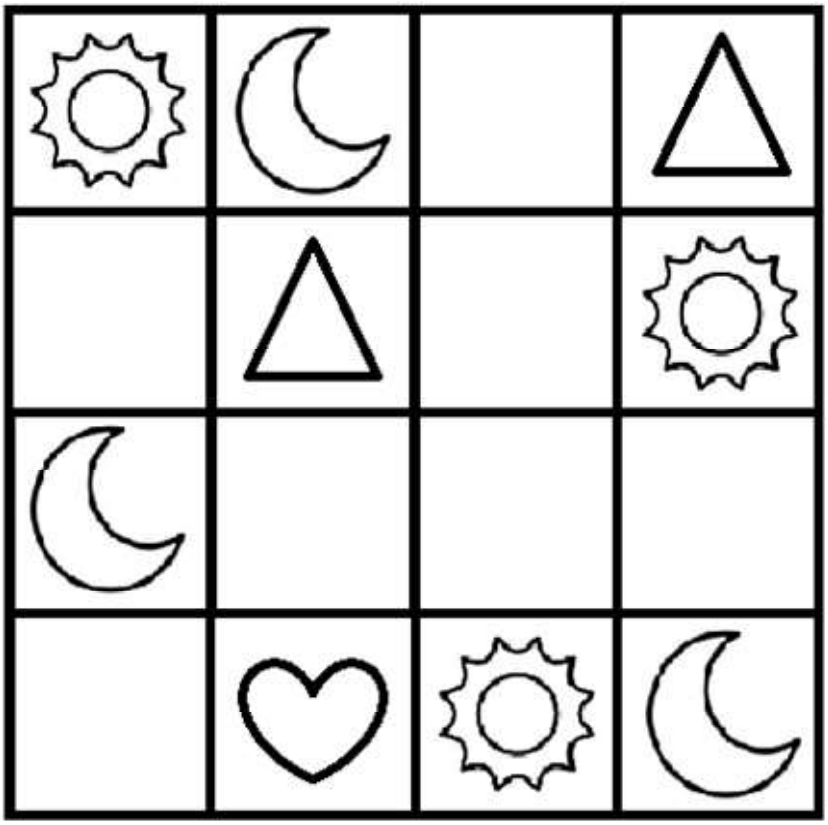

9 ЗАДАЧА

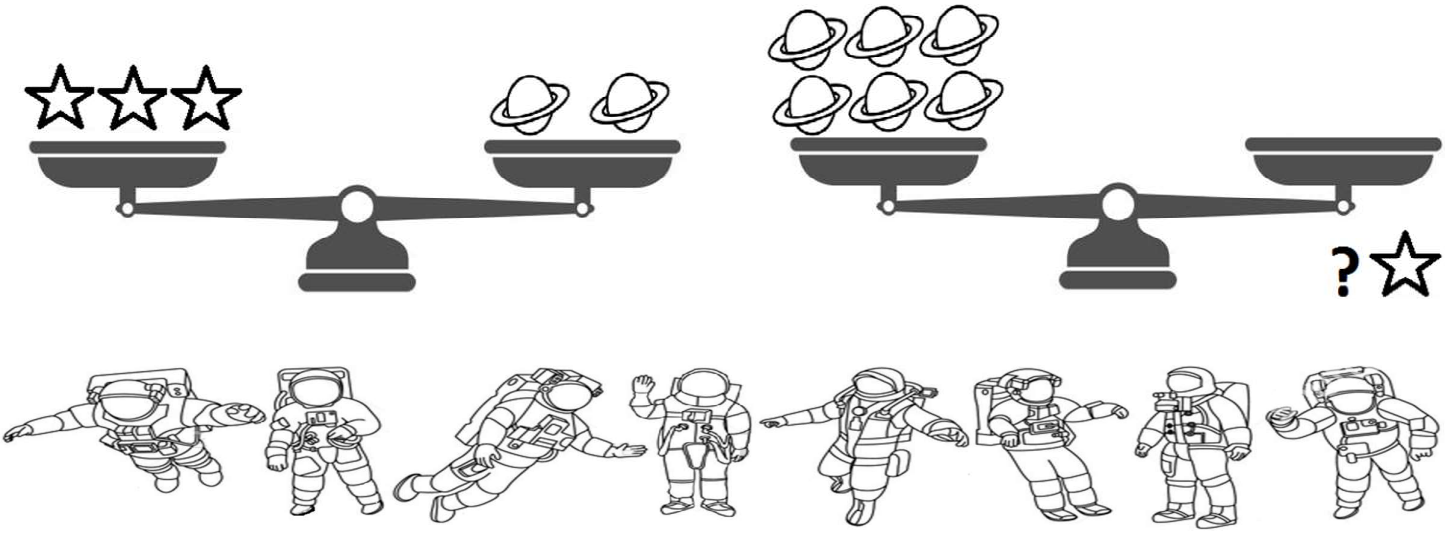

10 ЗАДАЧА

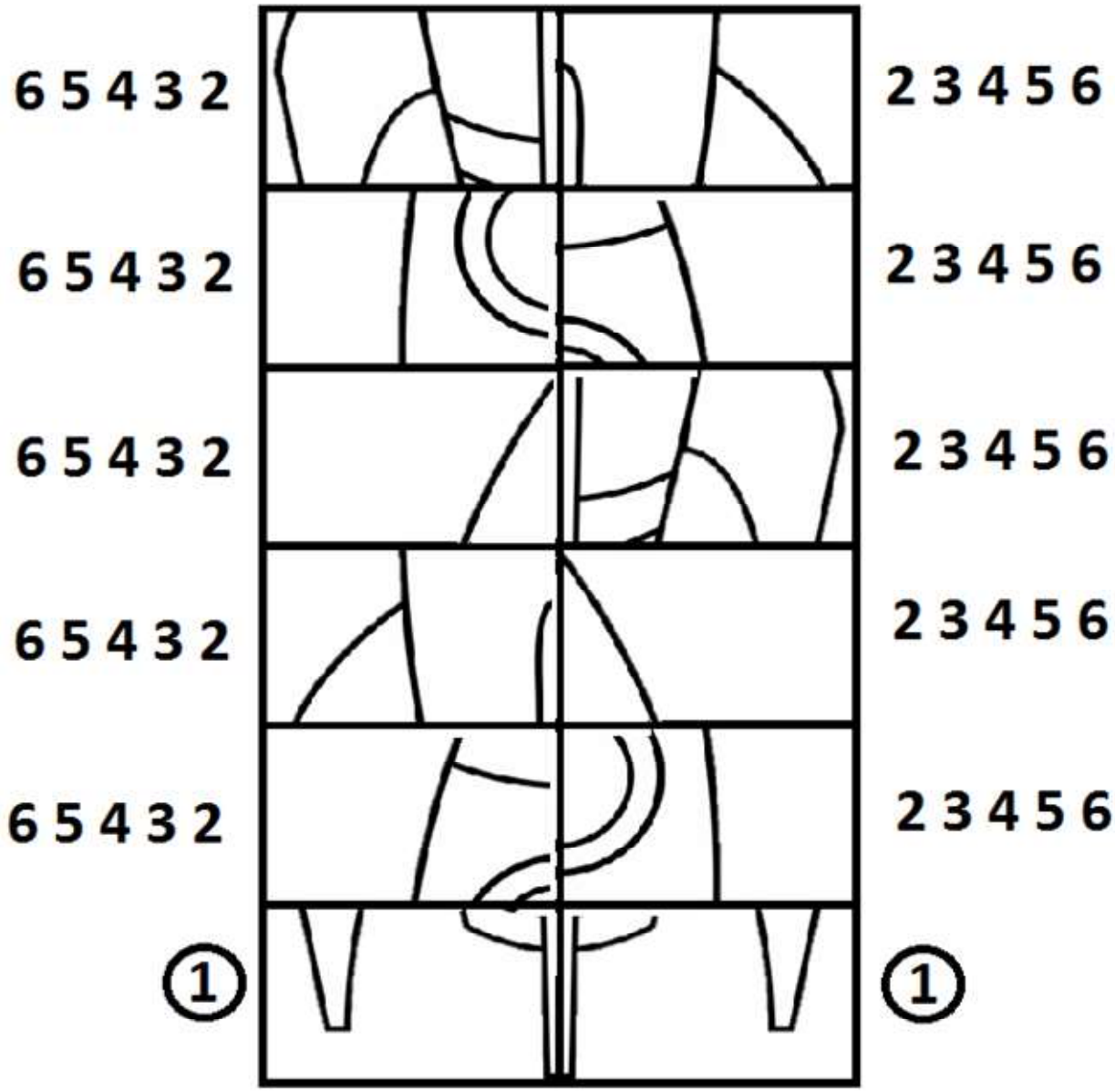